Theory of machines

Homework number: [1]

Student name:_____

Student registration number:_____

Class number: ○ class [1] 12:10 – 13:00 ○ class [2] 12:45 – 14:15

Assignment: find the mobility for the following mechanisms

Mechanism 1:

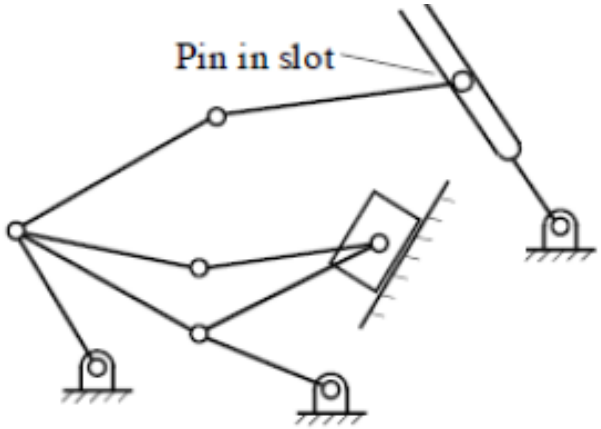

Mechanism 2:

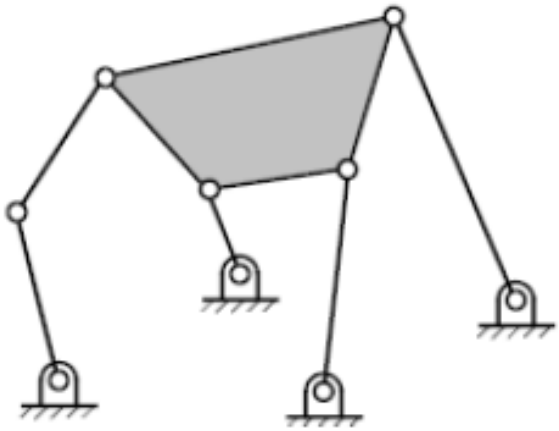

Mechanism 3:

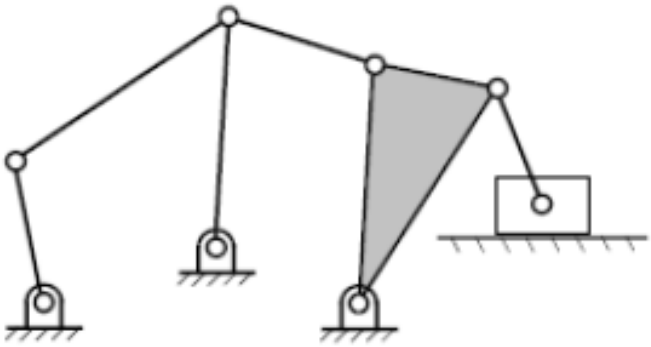

Mechanism 4:

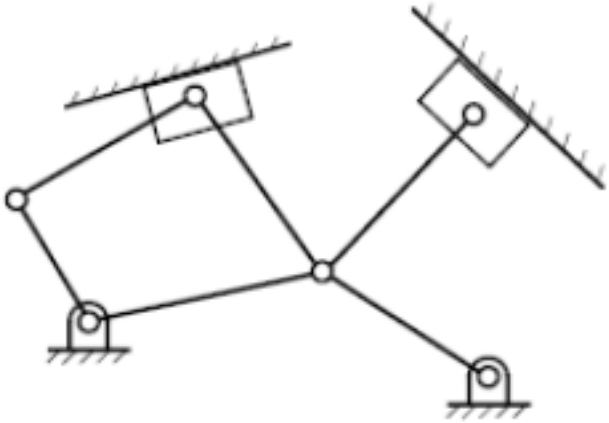